VICTORIAN CURRICULUM AND ASSESSMENT AUTHORITY

Victorian Certificate of Education
2017

SUPERVISOR TO ATTACH PROCESSING LABEL HERE

STUDENT NUMBER | | | | | | | | | Letter | |

VCE VET EQUINE STUDIES

Written examination

Thursday 9 November 2017

Reading time: 9.00 am to 9.15 am (15 minutes)
Writing time: 9.15 am to 10.45 am (1 hour 30 minutes)

QUESTION AND ANSWER BOOK

Structure of book

Section	*Number of questions*	*Number of questions to be answered*	*Number of marks*
A	20	20	20
B	22	22	80
			Total 100

- Students are permitted to bring into the examination room: pens, pencils, highlighters, erasers, sharpeners and rulers.
- Students are NOT permitted to bring into the examination room: blank sheets of paper and/or correction fluid/tape.
- No calculator is allowed in this examination.

Materials supplied
- Question and answer book of 15 pages
- Answer sheet for multiple-choice questions

Instructions
- Write your **student number** in the space provided above on this page.
- Check that your **name** and **student number** as printed on your answer sheet for multiple-choice questions are correct, **and** sign your name in the space provided to verify this.
- All written responses must be in English.

At the end of the examination
- Place the answer sheet for multiple-choice questions inside the front cover of this book.

Students are NOT permitted to bring mobile phones and/or any other unauthorised electronic devices into the examination room.

© VICTORIAN CURRICULUM AND ASSESSMENT AUTHORITY 2017

SECTION A – Multiple-choice questions

Instructions for Section A

Answer **all** questions in pencil on the answer sheet provided for multiple-choice questions.
Choose the response that is **correct** or that **best answers** the question.
A correct answer scores 1; an incorrect answer scores 0.
Marks will **not** be deducted for incorrect answers.
No marks will be given if more than one answer is completed for any question.

Question 1
A standardbred, a quarter horse and a thoroughbred are all examples of which type of horse?
A. warm blood
B. light horse
C. draft
D. pony

Question 2
Tumours formed from the cells that produce pigment in the skin are called
A. cysts.
B. warts.
C. sarcoids.
D. melanomas.

Question 3
A horse has a body condition score of 3.
This horse is
A. obese.
B. overweight.
C. underweight.
D. in ideal condition.

Question 4
Strangles is a disease that affects which physiological system?
A. circulatory
B. respiratory
C. endocrine
D. nervous

Question 5
What is the normal temperature range for a healthy adult horse?
A. 32–35 °C
B. 35–36 °C
C. 37–38 °C
D. 37–40 °C

Question 6

The hindgut consists of the

A. colon and caecum.

B. caecum and rectum.

C. colon and small intestine.

D. small intestine and caecum.

Question 7

A condition known as bighead is commonly caused by a deficiency of calcium.

Which one of the following feeds would put a horse most at risk of developing bighead?

A. grass hay

B. oaten hay

C. tropical pasture

D. native dry pasture

Question 8

What is the common name given to large strongyles?

A. threadworms

B. bloodworms

C. tapeworms

D. pinworms

Question 9

When a horse is moving, concussion in the hind limb is mostly absorbed by the

A. hock.

B. stifle.

C. femur.

D. fetlock.

Question 10

Homeostasis and regulation of blood pressure and volume are functions of the

A. digestive and cardiovascular systems.

B. digestive and endocrine systems.

C. digestive and lymphatic systems.

D. digestive and urinary systems.

Question 11

Supplementary feeding refers to

A. providing vitamins and minerals in a ration.

B. providing any feed in addition to pasture.

C. adding extra concentrates to a ration.

D. adding extra protein to a ration.

Question 12

The maximum length of a horse's stride is determined by the

A. angle of the pastern.

B. length of the cannon.

C. angle of the shoulder.

D. length of the forearm.

Question 13

Hunter's bump is a painful condition that affects a horse's

A. fetlock.

B. pelvis.

C. knee.

D. hock.

Question 14

Ringworm is a contagious skin condition caused by a

A. worm.

B. virus.

C. fungus.

D. parasite.

Question 15

In which part of the equine digestive system are starch molecules in grains digested?

A. small intestine

B. stomach

C. caecum

D. colon

Question 16

Inflammation of the plantar tarsal ligament is commonly referred to as a

A. thoroughpin.

B. spavin.

C. splint.

D. curb.

Question 17

An overly long, sloping front pastern can predispose a horse to excessive

A. strain on the suspensory ligament.

B. concussion in the fetlock joint.

C. strain on the extensor tendon.

D. concussion in the knee joint.

Question 18

Where is a subcutaneous injection administered?

A. into the bloodstream

B. into the muscle

C. under the skin

D. into a joint

Question 19

Soybean meal is very high in

A. crude protein.

B. phosphorus.

C. crude fibre.

D. calcium.

Question 20

Inflammation of the skin caused by an allergic reaction or by a fungal or bacterial infection is the main symptom of

A. galls.

B. fibroma.

C. dermatitis.

D. folliculitis.

END OF SECTION A
TURN OVER

SECTION B

Instructions for Section B

Answer **all** questions in the spaces provided.

Question 1 (1 mark)
What is the main sign of Australian stringhalt?

_____

Question 2 (1 mark)
Hydration status is an important indicator of horse health.

What does the test for hydration status involve?

_____

_____

Question 3 (1 mark)
Describe the footfalls of the pacing gait.

_____

_____

Question 4 (3 marks)
Any injury that a horse sustains may be accompanied by inflammation.

a. Give two indications that inflammation may be present. 2 marks

1. _____

2. _____

b. What first-aid treatment can be given for inflammation? 1 mark

_____

Question 5 (3 marks)
Give three reasons why hay would be considered of poor quality and unsuitable to feed to horses.

1. _____

2. _____

3. _____

Question 6 (2 marks)
Explain what a zoonotic disease is and give one example relating to horses in Australia.

Explanation _____

_____

Example _____

Question 7 (2 marks)
Explain the difference between the gait abnormalities of overreaching and forging.

_____

_____

_____

Question 8 (1 mark)
What is the common name for the condition that may occur in a fit horse in regular, moderate-to-hard work if the grain component of its feed ration is not reduced on a rest day?

_____

Question 9 (4 marks)

It is important that a horse has the correct ratio of calcium (Ca) to phosphorus (P) in its feed ration.

a. What is the correct Ca:P ratio for each of the following? 2 marks

- A growing horse _____
- A mature horse _____

b. Name one feedstuff that is high in 2 marks

- calcium

_____

- phosphorus.

_____

Question 10 (2 marks)

Explain why the forelegs of a horse are more likely to sustain injury than the hind legs.

_____

_____

Question 11 (7 marks)

Retained afterbirth after foaling, an extended non-weight-bearing lameness in one leg and obesity may cause a serious condition in horses.

a. What is the correct veterinary term for this condition? 1 mark

_____

b. Give three possible signs of the condition named in **part a.** 3 marks

1. _____
2. _____
3. _____

c. If the condition named in **part a.** is left untreated, what would be the physiological consequence? Explain how this consequence occurs. 3 marks

_____

_____

_____

Question 12 (4 marks)

Joint injuries are common in horses. Some of these injuries have preventable causes, such as overworking a horse. Other injuries are caused by issues over which trainers have no control.

a. State two examples of preventable causes of joint injury, other than overworking a horse. 2 marks

1. _____

2. _____

b. Suggest two unpreventable causes of joint injury, excluding accidents. 2 marks

1. _____

2. _____

Question 13 (2 marks)

Describe the function of the endocrine system and provide an example of an illness or abnormality that affects this system.

Description _____

_____

Example _____

Question 14

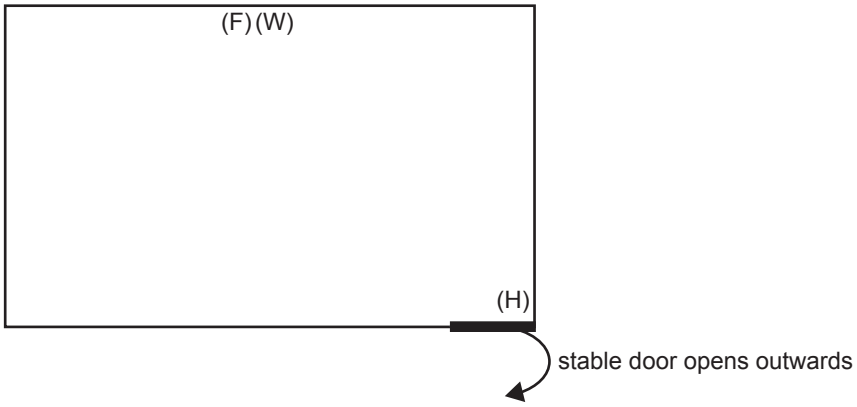

Figure 1

(7 marks)

Consider the locations of the feed bin (F), water bucket (W) and hay net (H) in the diagram of a stable depicted in Figure 1.

a. Identify three potential problems that could arise due to the arrangement depicted in Figure 1. 3 marks

1. _____

2. _____

3. _____

b.

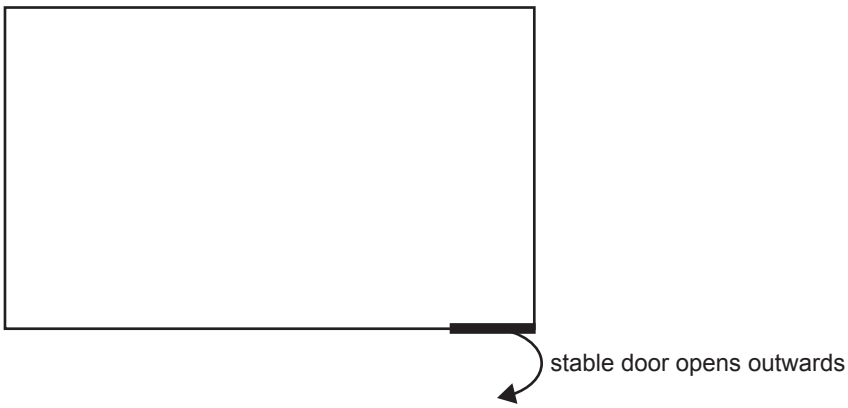

On the diagram below, mark where the feed bin (F), water bucket (W) and hay net (H) should be located and explain the reasons for marking these locations. 4 marks

_____

_____

_____

_____

Question 15 (6 marks)

a. What are two functions that the male and female equine reproductive systems have in common? 2 marks

1. _____ 2. _____

b. Explain each of the following problems that can occur with equine reproductive systems and describe how each affects fertility. 4 marks

- Cryptorchidism

Explanation _____

_____

Description _____

_____

- Pooling urine

Explanation _____

_____

Description _____

_____

Question 16 (9 marks)

Different horse breeds are used for different purposes because of their breed characteristics and conformation features.

For each of the following purposes, select an appropriate horse breed and give reasons for your selection, making reference to their breed characteristics and conformation features.

- A horse to pull a wagon at a family holiday camp

Breed _____

Reasons _____

_____

_____

- A pony club mount for a confident eight-year-old beginner rider

Breed _____

Reasons _____

_____

_____

- A horse for stock work

Breed _____

Reasons _____

_____

_____

Question 17 (4 marks)

It is important to monitor the individual eating behaviours of horses.

a. Describe three examples of eating behaviours that could indicate a potential health problem in a horse. 3 marks

1. _____

2. _____

3. _____

b. For one of the examples described in **part a.**, explain the associated potential health problem. 1 mark

Example _____

Health problem _____

_____

Question 18 (4 marks)

At the first morning check of horses at a racing stable, a particular horse presents with the following signs:

- loss of appetite (feed left in bin)
- lethargy
- sweating
- nasal discharge
- visibly increased respiratory rate

The horse attended a race meeting the previous day.

Outline four biosecurity measures that should be taken in this situation.

1. _____

2. _____

3. _____

4. _____

Question 19 (4 marks)
Roaring is an equine respiratory disorder.

a. What is the cause of roaring? 1 mark

_____

b. Which specific part of the respiratory system is affected by roaring? 1 mark

_____

c. Give two signs that could indicate a horse is a roarer. 2 marks

1. _____ 2. _____

Question 20 (3 marks)
Gastric ulcers occur most commonly in performance horses and foals.

a. What are two signs that a foal may be affected by gastric ulcers? 2 marks

1. _____ 2. _____

b. Give **one** reason why a foal might develop gastric ulcers. 1 mark

_____

Question 21 (4 marks)
Other than regular worming or drenching of horses, what are two strategies for minimising the worm burden? Explain why each strategy is effective.

Strategy 1 _____

Explanation _____

_____

Strategy 2 _____

Explanation _____

_____

Question 22 (6 marks)

Describe each of the following conformation faults and explain how each could have a negative impact on the health or soundness of a horse.

- Parrot mouth

Description _____

_____

Explanation of negative impact _____

_____

- Flat feet

Description _____

_____

Explanation of negative impact _____

_____

- Calf knees

Description _____

_____

Explanation of negative impact _____

_____

END OF QUESTION AND ANSWER BOOK